AFM Name _____

Unit 2 Day 1 Notes – Right Triangle Trig. Date _____

Things to recall from previous courses about right triangles:

- The angles of a triangle add up to 180 degrees.
- One angle is 90 degrees, therefore leaving the other angles to be acute (less than 90 degrees). Why? Because if the angles add up to 180 and one is 90, the other two have to be less than 90 together or otherwise it would be greater than 180 degrees.
- The side across from the right angle is called the hypotenuse. This is always the longest side
- θ = theta, the measure of an angle (could be degrees or radians but we will use degrees for right now).
- If you know 2 sides of a right triangle, you can find the other using the Pythagorean Theorem. $a^2 + b^2 = c^2$ (Whatever it equals squared must be the hypotenuse. It is NOT necessarily side c each time in each triangle, it just depends on how it is labeled)
- Each angle is represented with a capital letter and its corresponding side is represented by the lower case letter of that.

Pythagorean Theorem

a. Pythagorean Theorem is used to find missing sides in a triangle.

b. "a" and "b" represent the _____

c. "c" represents the _____

d. Examples: Find the missing sides using Pythagorean Theorem

i.

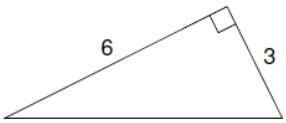

2.

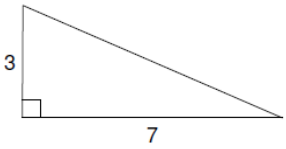

3.

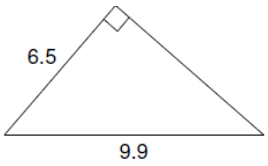

4.

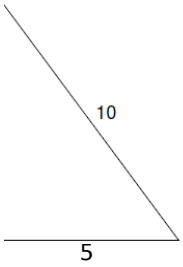

Labeling Triangles

In a triangle, the location of theta determines the location of our opposite and adjacent sides. Opposite – straight across from (opposite of it), and adjacent – right next to. (Hypotenuse is always the side opposite the right angle.)

Ex:

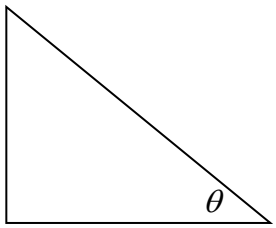

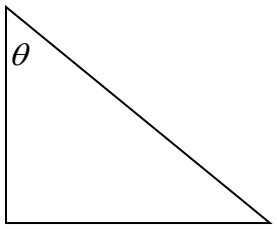

SOHCAHTOA

SOHCAHTOA is used to help find missing sides and angles in a right triangle when Pythagorean Theorem does not work!

S (sine) **O** (opposite) **H** (hypotenuse

C (cosine) **A** (adjacent) **H** (hypotenuse) →

T (tangent) **O** (opposite) **A** (adjacent) →

CSC=---------- SEC= ---------- COT=----------

Given the following, find the six trig ratios. (This means, don't find angles, just set up the sides based on the ratios under SOH-CAH-TOA).

5.

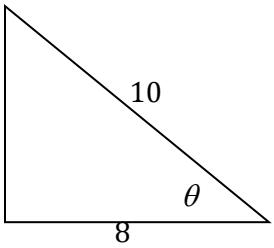

6. Find all 6 trig ratios if $\sin\theta = \frac{3}{5}$

7. Find all 6 trig ratios is $\cot\theta = \frac{2}{3}$

Finding Missing Sides of Triangles

Setting up Trigonometry Ratios and Solving for Sides

i. _____ (NOT the right angle)
ii. _____ (Opposite, Adjacent, Hypotenuse)
iii. _____:
- ✓ _____ if we have the opposite and hypotenuse
- ✓ _____ if we have the adjacent and the hypotenuse
- ✓ _____ if we have the opposite and the adjacent

iv. Set up the proportion and solve for x!

Example: Solve for x

8.

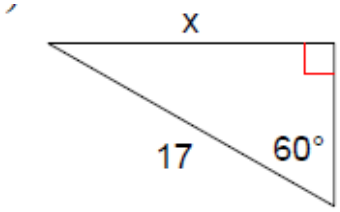

Finding Missing Angles of Triangles

Setting up Trigonometry Ratios and Solving for Angles

i. Select a given angle (NOT the right angle)
ii. Label your sides (Opposite, Adjacent, Hypotenuse)
iii. Decide which trig function you can use:
- ✓ SOH if we have the opposite and hypotenuse
- ✓ CAH if we have the adjacent and the hypotenuse
- ✓ TOA if we have the opposite and the adjacent

iv. Solve the equation … You will need to use an inverse trig function to solve equation!

Example: Find the measure of angle A

9.

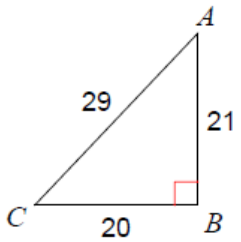

10. A power line snaps in half because of a tornado. It breaks into 2 pieces and forms a right angle with the ground. The top of the power line rests 27 feet from the base of the pole and forms a 20° angle with the ground. Find the original height of the power line before the storm.