Unit 6 Day 5 CW/HW

Write all probabilities as a percent rounded to one decimal place, if necessary.

1. Compete the following table using sums from rolling two dice. Us e the table to answer questions 2-5.

	1	2	3	4	5	6
1						
2						
3						
4						
5						
6						

2. 2 fair dice are rolled. What is the probability that the sum is even given that the first die that is rolled is a 2?

3. 2 fair dice are rolled. What is the probability that the sum is even given that the first die rolled is a 5?

4. 2 fair dice are rolled. What is the probability that the sum is odd given that the first die rolled is a 5?

5. Steve and Scott are playing a game of cards with a standard deck of playing cards. Steve deals Scott a black king. What is the probability that Scott's second card will be a red card?

6. Donna discusses with her parents the idea that she should get an allowance. She says that in her class, 55% of her classmates receive an allowance for doing chores, and 25% get an allowance for doing chores and are good to their parents. Her mom asks Donna what the probability is that a classmate will be good to his or her parents given that he or she receives an allowance for doing chores. What should Donna's answer be?

7. At a local high school, the probability that a student speaks English and French is 15%. The probability that a student speaks French is 45%. What is the probability that a student speaks English, given that the student speaks French?

8. On a game show, there are 16 questions: 8 easy, 5 medium-hard, and 3 hard. If contestants are given questions randomly, what is the probability that the first two contestants will get easy questions?

9. On the game show above, if the first contestant got an easy question, what is the probability the second contestant will get a hard question?

10.

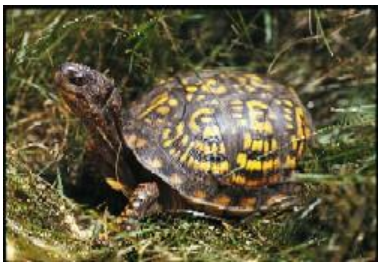

Animals on the endangered species list are given in the table below by type of animal and whether it is domestic or foreign to the United States. Complete the table and answer the following questions.

	Mammals	Birds	Reptiles	Amphibians	Total
Domestic	63	78	14	10	
Foreign	251	175	64	8	
Total					

An endangered animal is selected at random. What is the probability that it is:

a. a bird found in the United States?

b. foreign or a mammal?

c. domestic?

d. a bird given that it is found in the United States?

e. a bird given that it is foreign?

11.

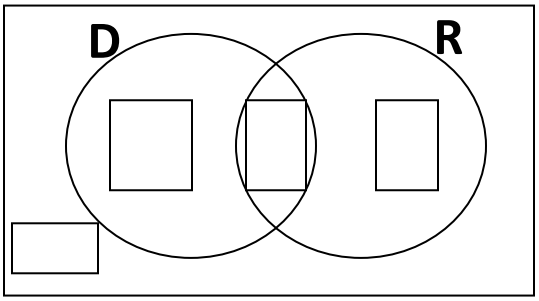

Using the table in #10, fill in the Venn Diagram looking at the events **D**: Domestic and **R**: Reptiles.

Answer the questions below.

a. P(D and R)

b. P(D or R)

c. $P(R^C)$

d. $P(D \mid R)$

e. $P(R \mid D)$

f. Write in words what part d.) and part e.) notation means and although they appear similar, why are their probabilities different?

g. Challenge! Explain what $P(R^C \mid D)$ is asking for and then find:

Unit 6 Day 5 CW/HW Answers

Write all probabilities as a percent rounded to one decimal place, if necessary.

1. Compete the following table using sums from rolling two dice. Us e the table to answer questions 2-5.

	1	2	3	4	5	6
1	2	3	4	5	6	7
2	3	4	5	6	7	8
3	4	5	6	7	8	9
4	5	6	7	8	9	10
5	6	7	8	9	10	11
6	7	8	9	10	11	12

2. 2 fair dice are rolled. What is the probability that the sum is even given that the first die that is rolled is a 2? 50%

3. 2 fair dice are rolled. What is the probability that the sum is even given that the first die rolled is a 5? 50%

4. 2 fair dice are rolled. What is the probability that the sum is odd given that the first die rolled is a 5? 50%

5. Steve and Scott are playing a game of cards with a standard deck of playing cards. Steve deals Scott a black king. What is the probability that Scott's second card will be a red card? 26/51

6. Donna discusses with her parents the idea that she should get an allowance. She says that in her class, 55% of her classmates receive an allowance for doing chores, and 25% get an allowance for doing chores and are good to their parents. Her mom asks Donna what the probability is that a classmate will be good to his or her parents given that he or she receives an allowance for doing chores. What should Donna's answer be? $.25/.55 = 45.5\%$

7. At a local high school, the probability that a student speaks English and French is 15%. The probability that a student speaks French is 45%. What is the probability that a student speaks English, given that the student speaks French? $.15/.45 = 33.3\%$

8. On a game show, there are 16 questions: 8 easy, 5 medium-hard, and 3 hard. If contestants are given questions randomly, what is the probability that the first two contestants will get easy questions? 23.3%

9. On the game show above, if the first contestant got an easy question, what is the probability the second contestant will get a hard question? 20%

	Mammals	Birds	Reptiles	Amphibians	Total
Domestic	63	78	14	10	165

10.

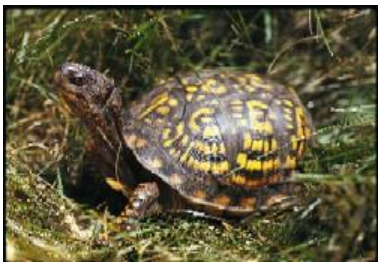

Animals on the endangered species list are given in the table below by type of animal and whether it is domestic or foreign to the United States. Complete the table and answer the following questions.

Foreign	251	175	64	8	498
Total	314	253	78	18	663

An endangered animal is selected at random. What is the probability that it is:

h. a bird found in the United States? 78/663 = 11.8%

i. foreign or a mammal? 498/663 + 314/663 – 251/663 = 84.6%

j. domestic? 165/663 or 55/221 or 24.9%

k. a bird given that it is found in the United States? 14/165 = 8.5%

l. a bird given that it is foreign? 175/498 = 35.1%

11.

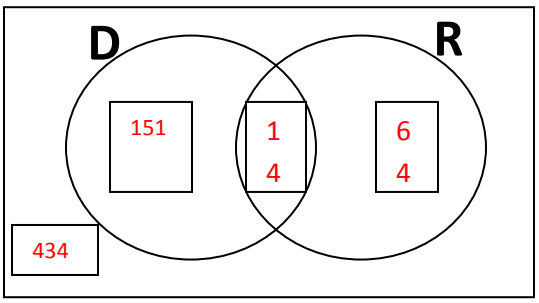

Using the table in #10, fill in the Venn Diagram looking at the events **D**: Domestic and **R**: Reptiles.

Answer the questions below.

a. P(D and R) 14/663 or 2.1%

b. P(D or R) 229/663 or 34.5%

c. $P(R^C)$ 585/663 or 88.2%

d. $P(D \mid R)$ 14/78 or 17.9%

e. $P(R \mid D)$ 14/165 or 8.5%

f. Write in words what part d.) and part e.) notation means and although they appear similar, why are their probabilities different? Asking for two different subsets. Overlap/circle R vs. overlap/circle D

g. Challenge! Explain what $P(R^C \mid D)$ is asking for and then find: Probability of not being a reptile given that the animal is domestic. 151/165 or 91.5%